Parent Guide

KS2 Test Examples

Monday 9 May 2022	English grammar, punctuation and spelling papers 1 and 2
Tuesday 10 May 2022	English reading
Wednesday 11 May 2022	Mathematics papers 1 and 2
Thursday 12 May 2022	Mathematics paper 3

Arithmetic (paper A)

Total of 36 questions in 30 minutes

26 $1\frac{1}{5} + 2\frac{1}{10} =$

1 mark

27 35% of 320 =

1 mark

22 $1\frac{3}{7} - \frac{4}{7} =$

1 mark

23

$$\begin{array}{r} 836 \\ \times \quad 27 \\ \hline \end{array}$$

Show your method

2 marks

Reasoning (papers B & C)

Total of 23 questions in 40 minutes each

8 In this sequence, the rule to get the next number is

Multiply by 2, and then add 3

Write the missing numbers.

	25	53	

13

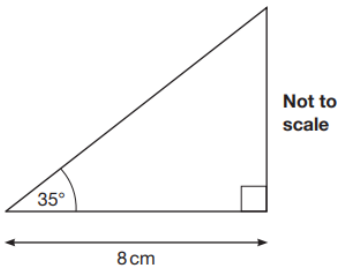

Here is a sketch of a triangle.

It is not drawn to scale.

Draw the full-size triangle **accurately** below.

23

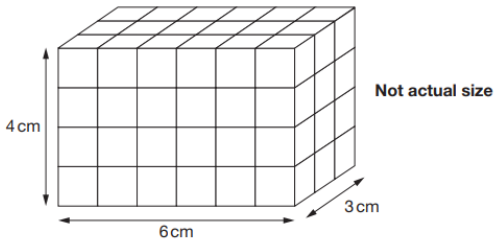

Amina made this cuboid using centimetre cubes.

Stefan makes a cuboid that is 5 cm longer, 5 cm taller and 5 cm wider than Amina's cuboid.

What is the **difference** between the number of cubes in Amina's and Stefan's cuboids?

Grammar Test

50 questions in 45 minutes

10 Insert a **semi-colon** in the correct place in the sentence below.

Frank would like to go to Cornwall next summer he might also visit France in the spring.

21 What is the **word class** of the underlined word?

Our school is bigger than theirs.

Tick **one**.

- a co-ordinating conjunction ☐
- a subordinating conjunction ☐
- a possessive pronoun ☐
- a relative pronoun ☐

47 Circle the three **determiners** in the sentence below.

William didn't have any cereal in the house, so he went out to buy some cornflakes.

Spelling

20 questions with no time limit

1. The dragon is an imaginary _____.

2. There was _____ food for everyone.

Reading

39 questions in 1 hour

4 Look at page 4.

Find and **copy one** word which shows that Joe is angry.

_____

7 What is Joe's mother thinking after she reads the letter?

Tick **one** thought.

I'm happy that the boys have finished their breakfast. ☐

I don't want the boys to realise how upset I am. ☐

I'm worried the boys will be late for school. ☐

I'll cook sweet-and-sour spaghetti for the boys later. ☐

39 What impressions do you get of the relationship between Piper and Micah?

Give **two** impressions, supporting your answer with evidence from the text.

1. _____

_____

_____

2. _____

_____

_____